Ce livret appartient à : .....

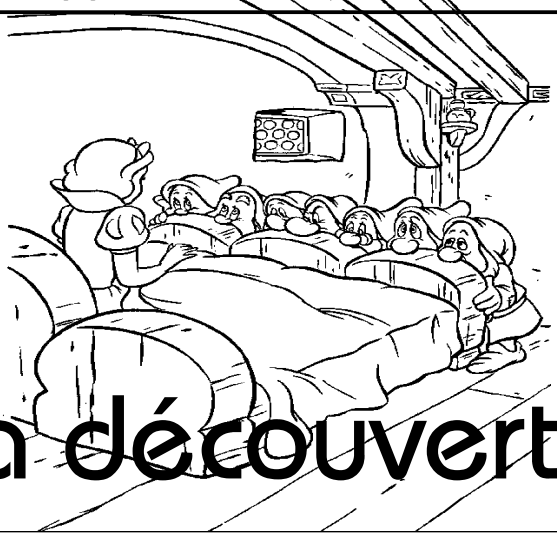

A la découverte de 8 !

1

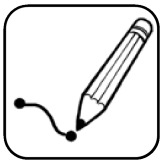

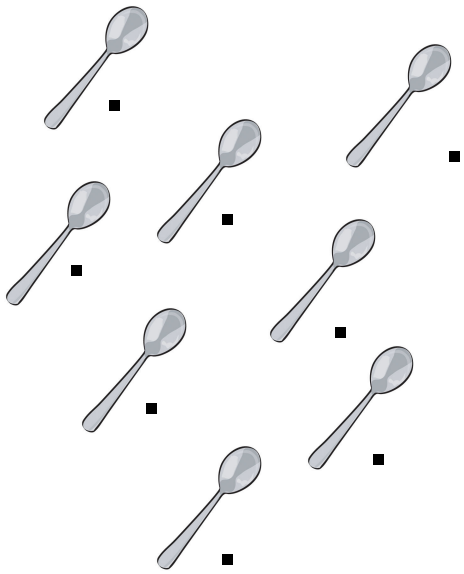

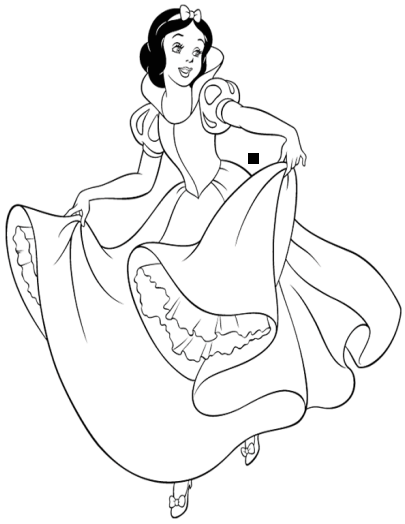

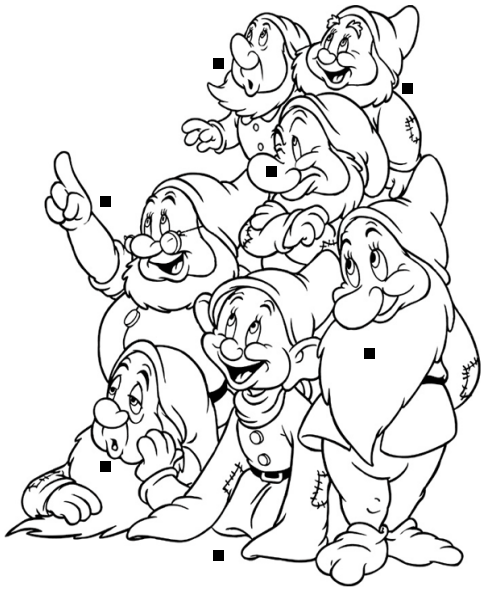

Y-a-t'il une cuillère pour chaque nain et Blanche - Neige ?

2

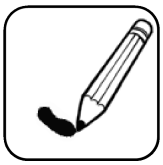

Colorie autant de nains que de chapeaux

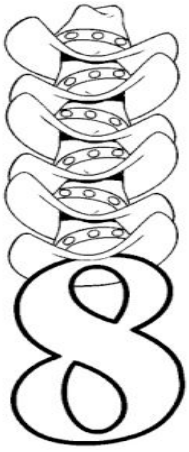

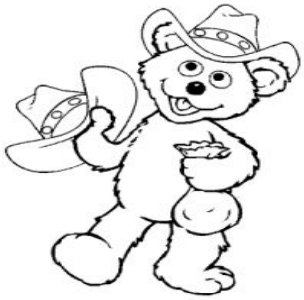

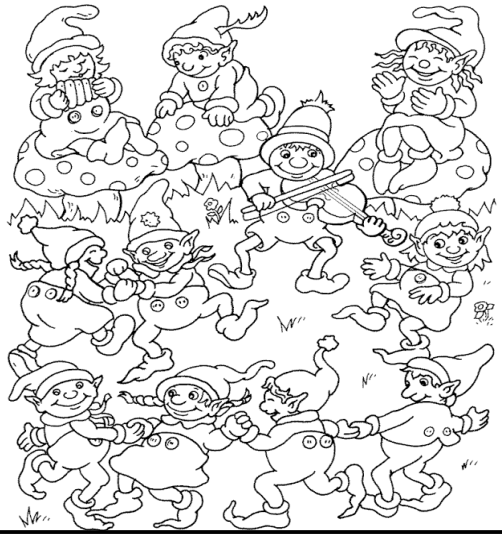

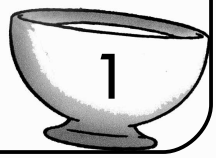

3

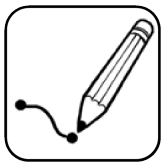

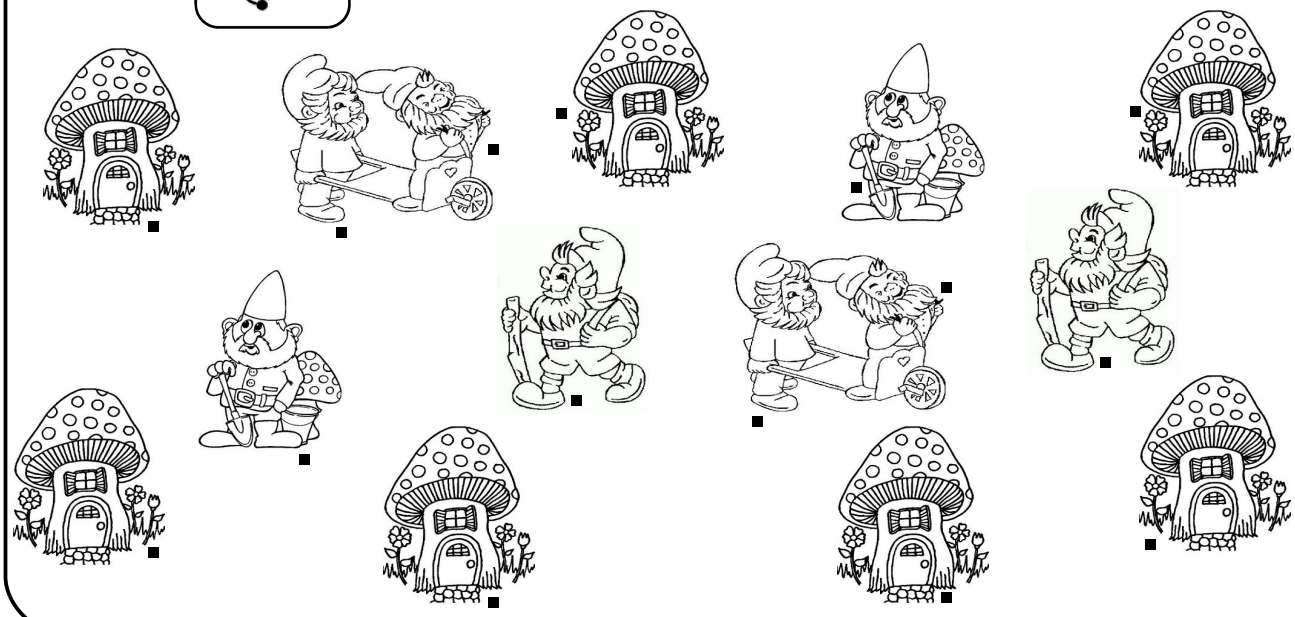

Y-a-t'il une maison pour chaque nain ?

4

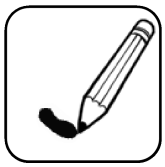

Colorie quand il y a 8 fruits.

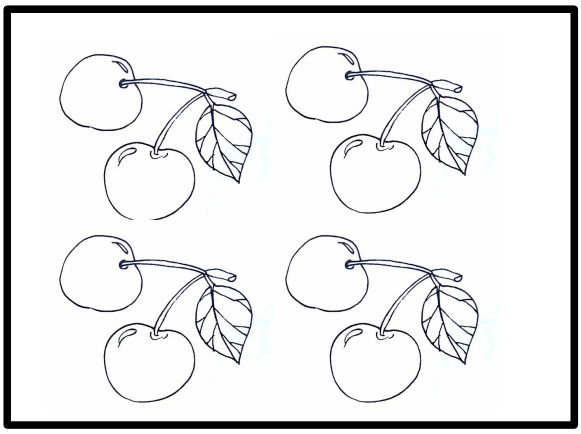

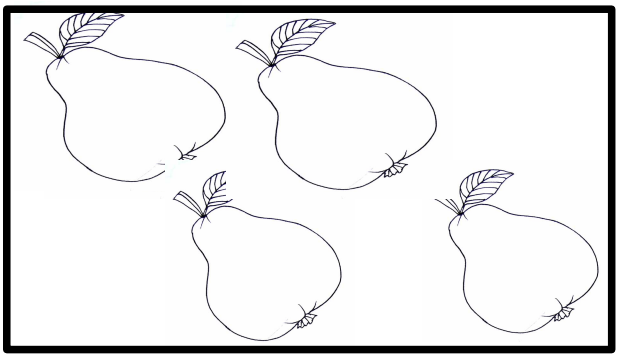

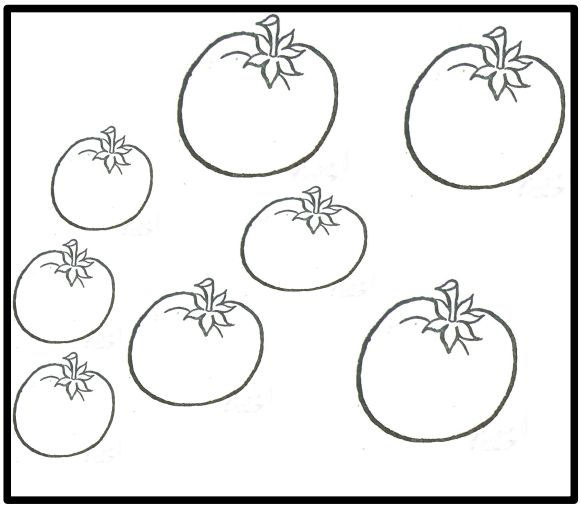

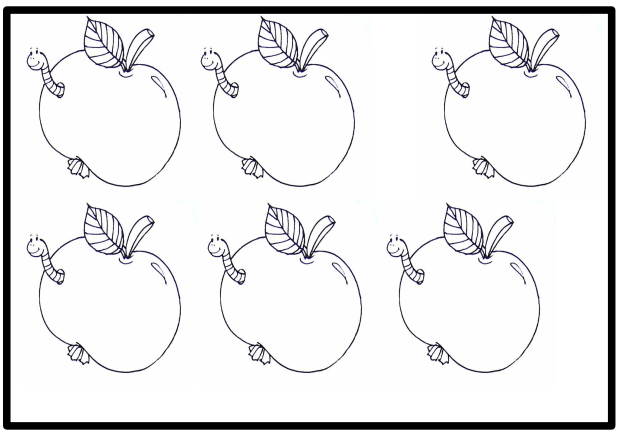

5 Fais des paquets de 8.

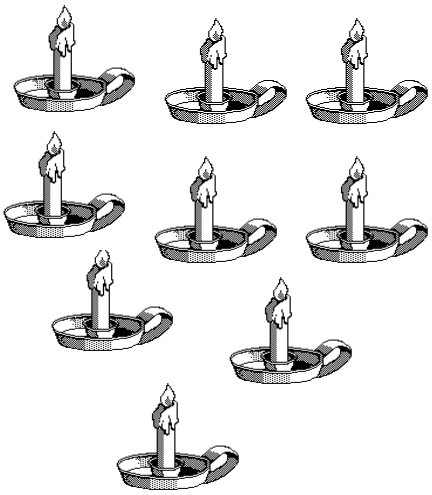

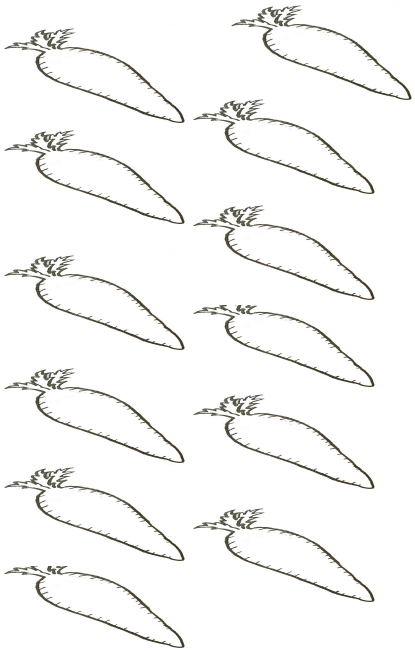

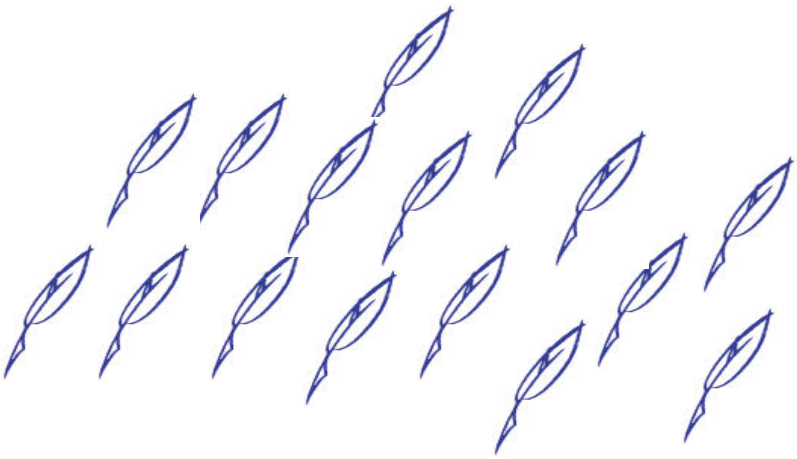

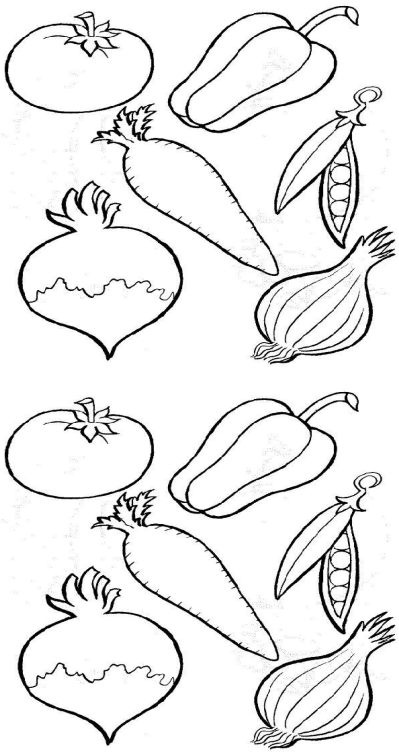

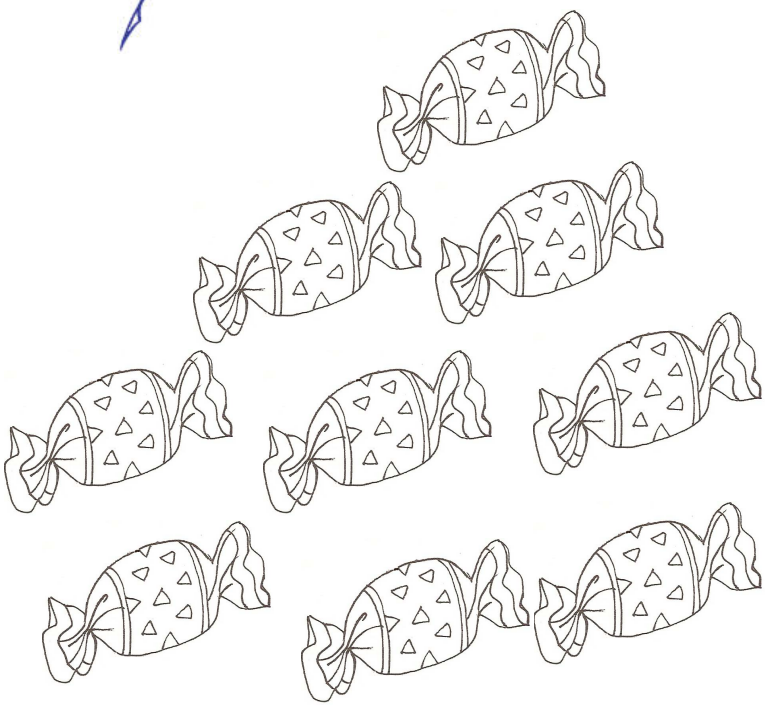

6

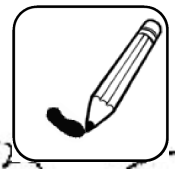

Colorie 8 fleurs et 8 bonbons.

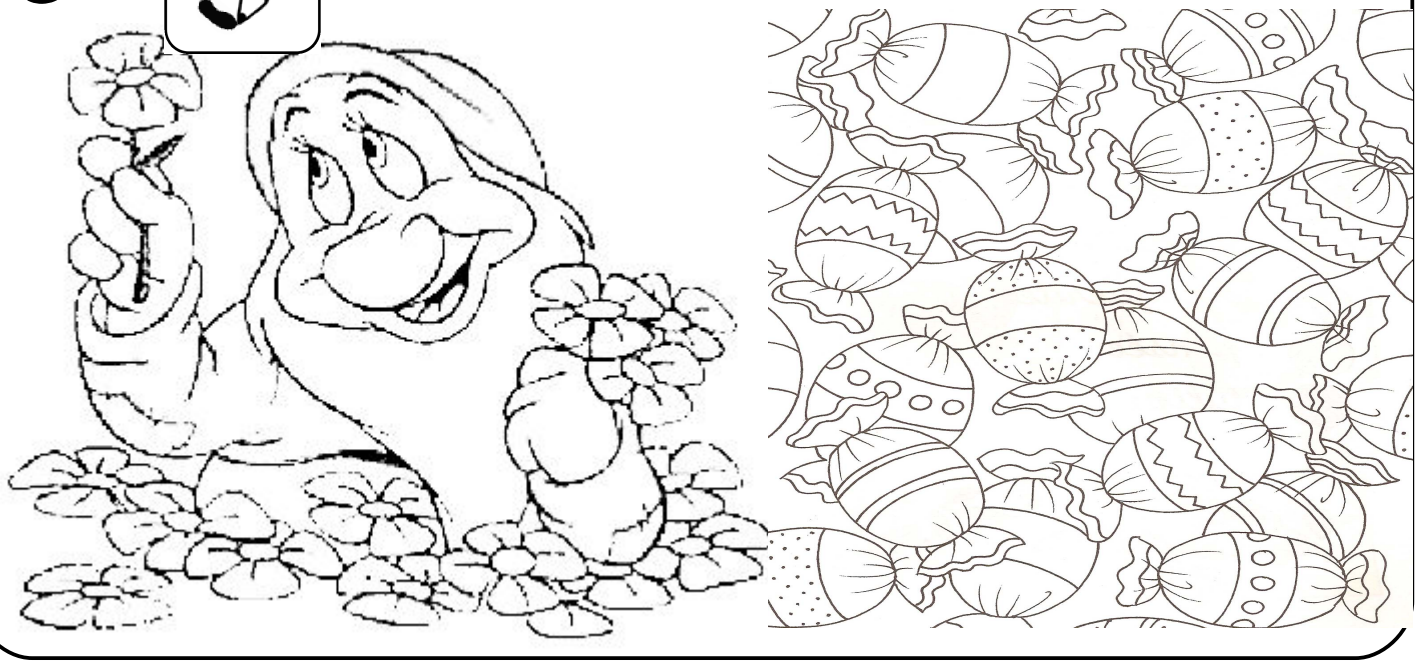

7

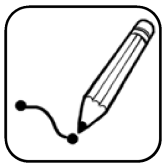

Classe ces étiquettes.

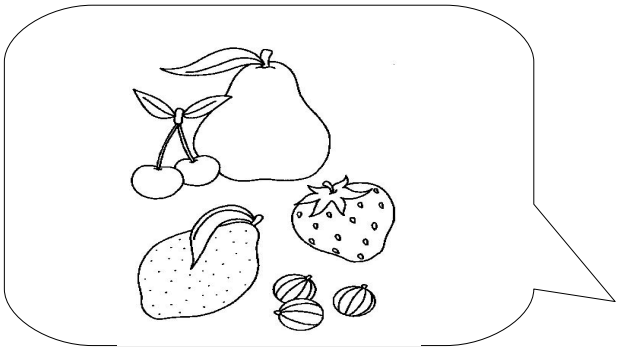

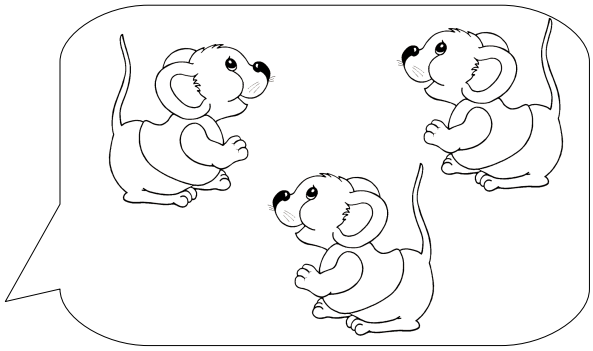

< 8	= 8	> 8

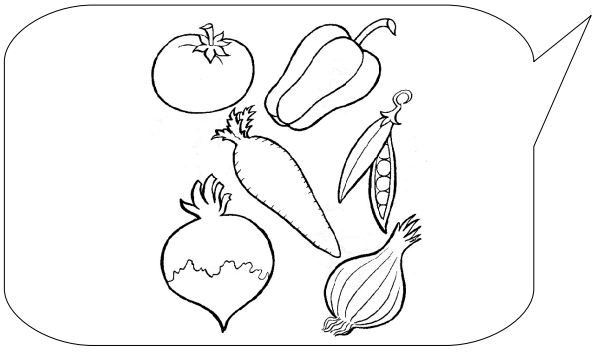

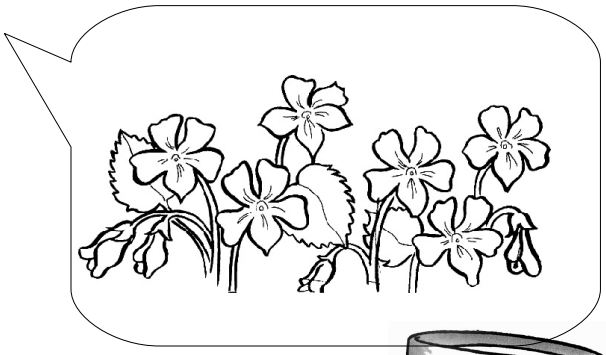

8

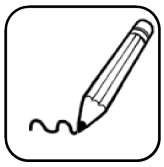

Complète pour faire 8.

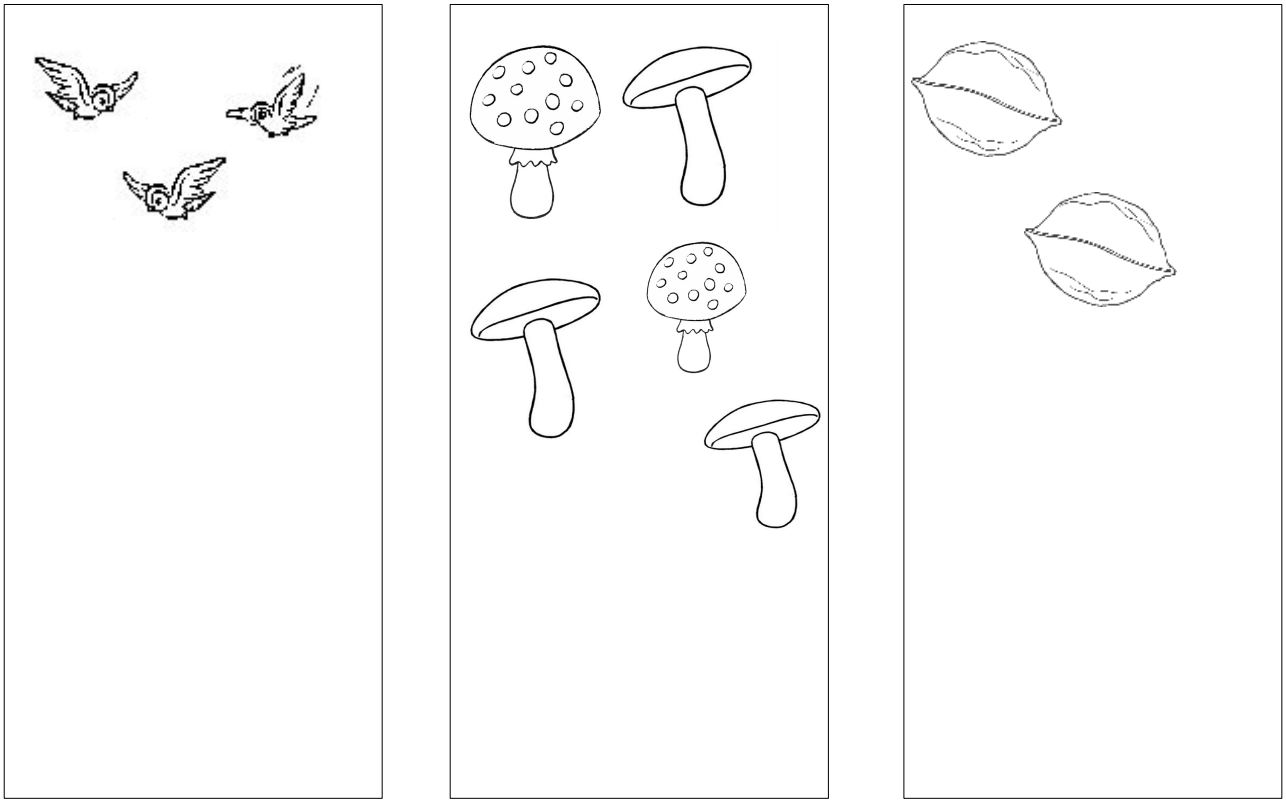

9

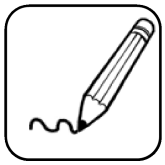

Corrige ces ensembles.

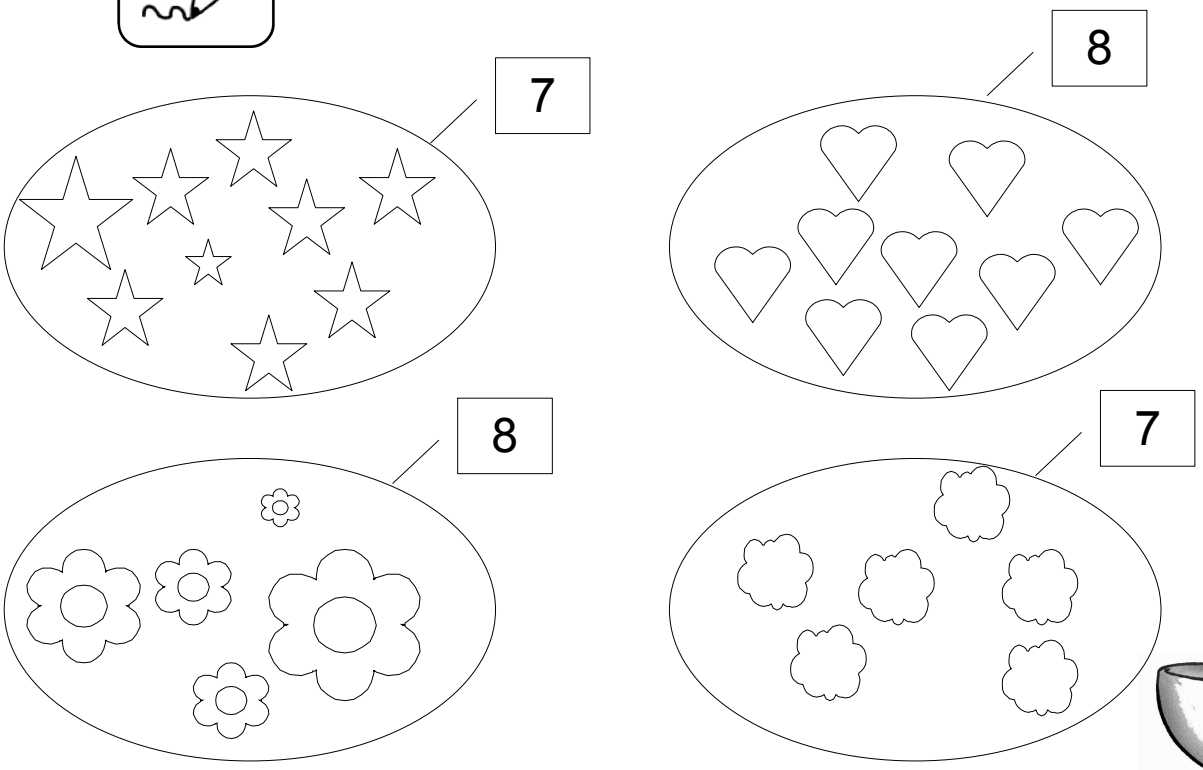

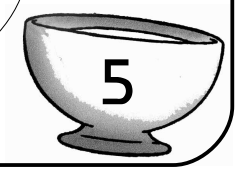

10 Ecris correctement.

8

8

11 Transforme le 8 selon ton imagination.

8

12 Colorie le huitième de chaque série.

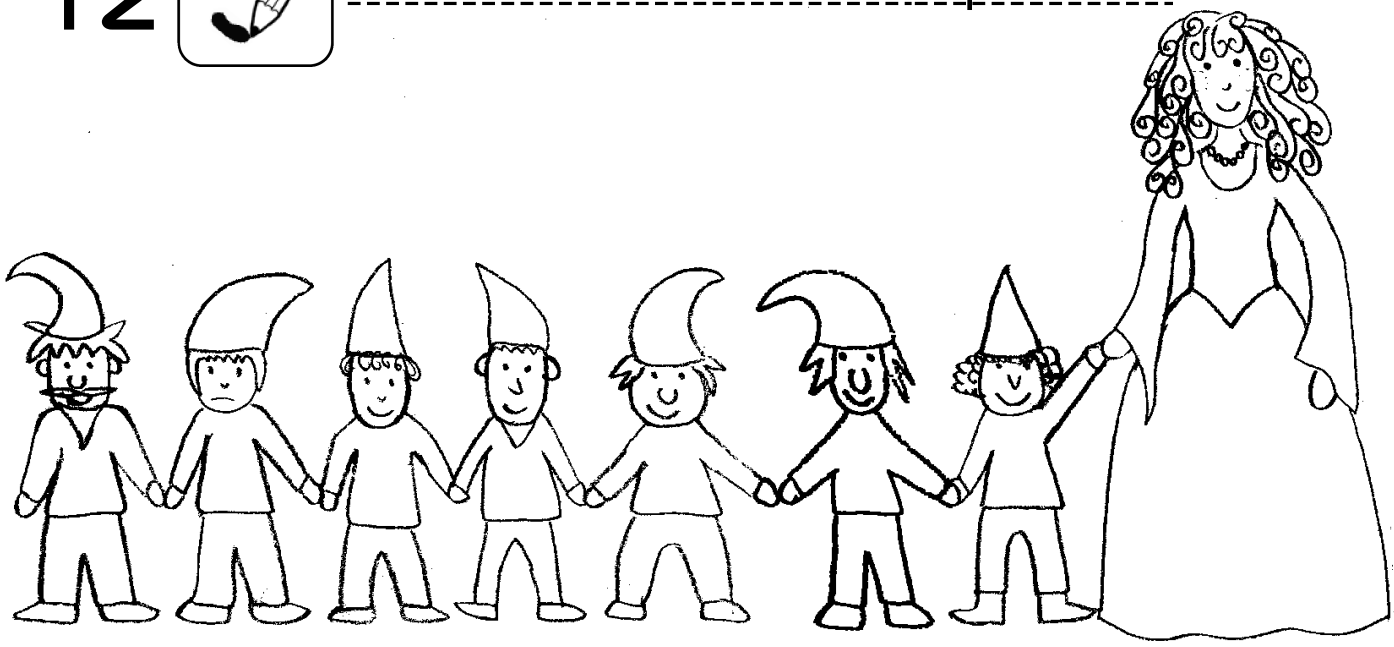

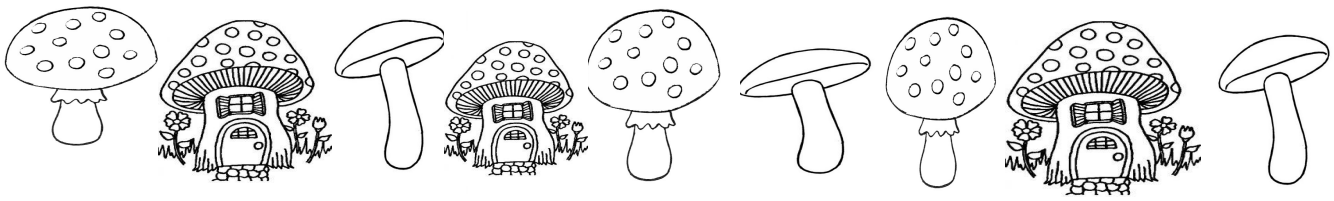

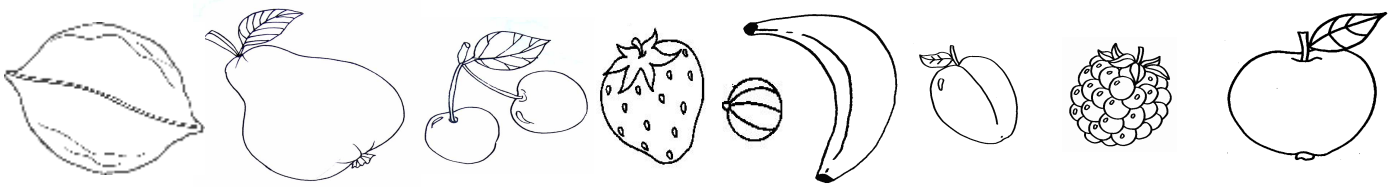

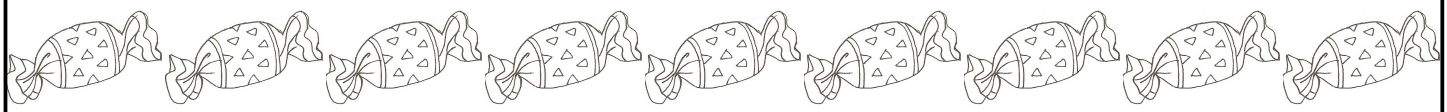

13 Complète ces chemins de nombres.

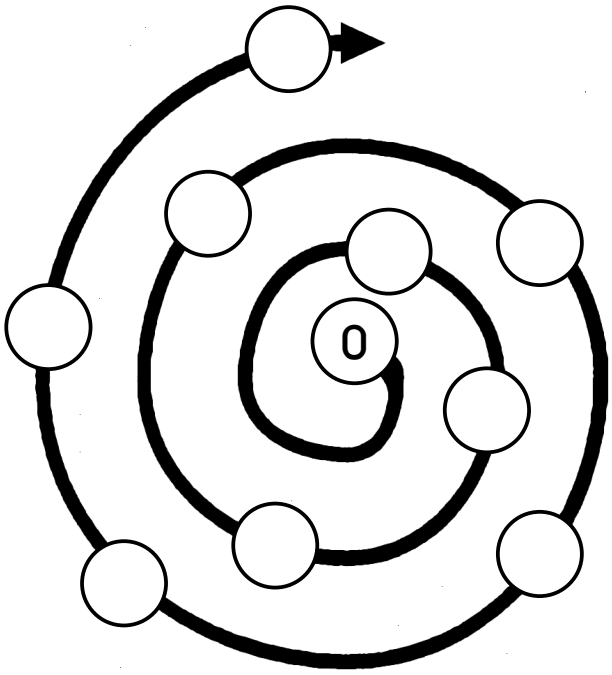

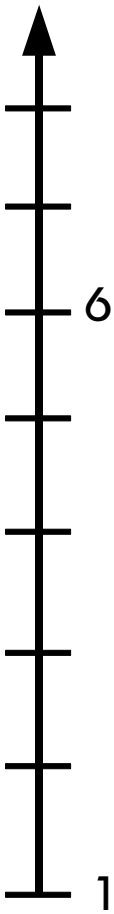

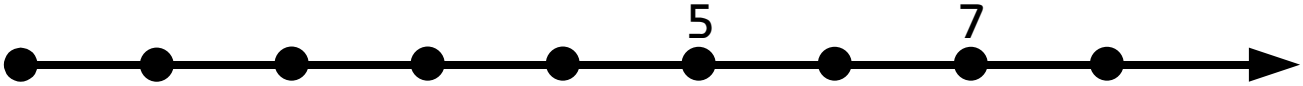

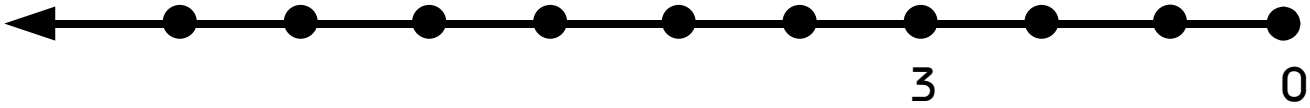

14 Classe du plus petit au plus grand.

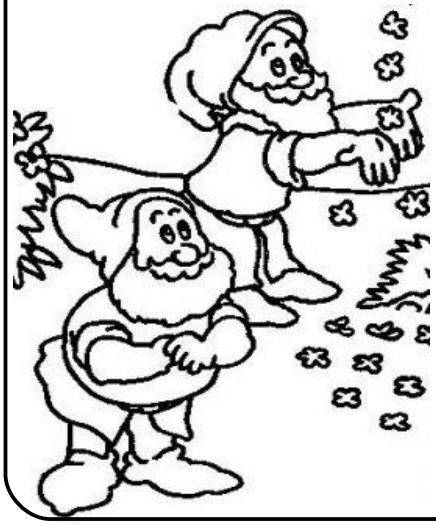

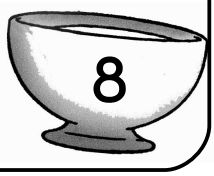

5 7 2

1

8

. < . < . < . < .

15 Corrige pour faire 8.

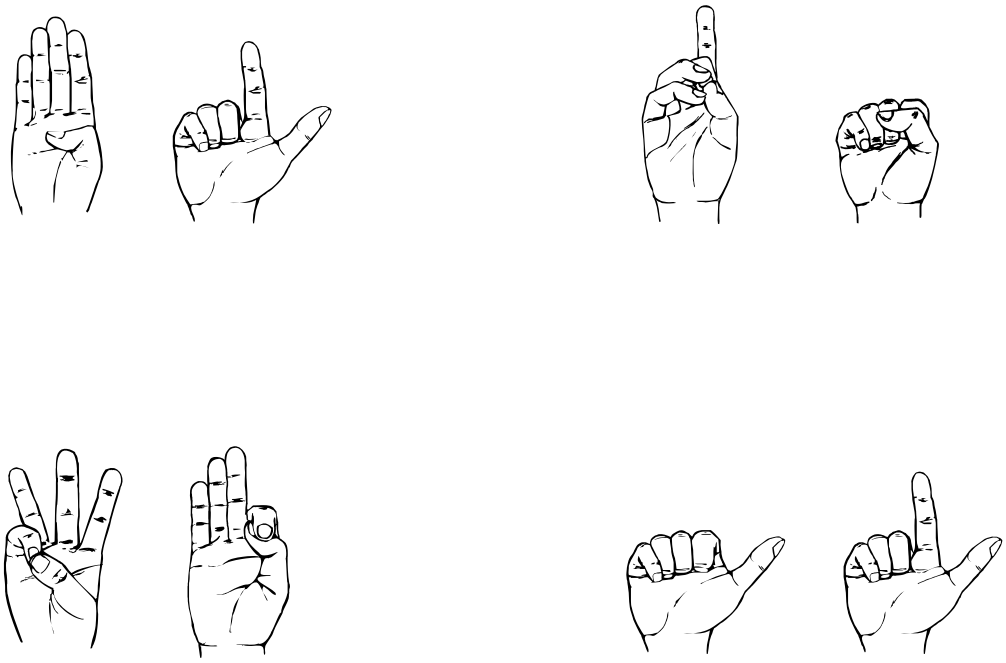

16 Entoure les photos du nombre 8.

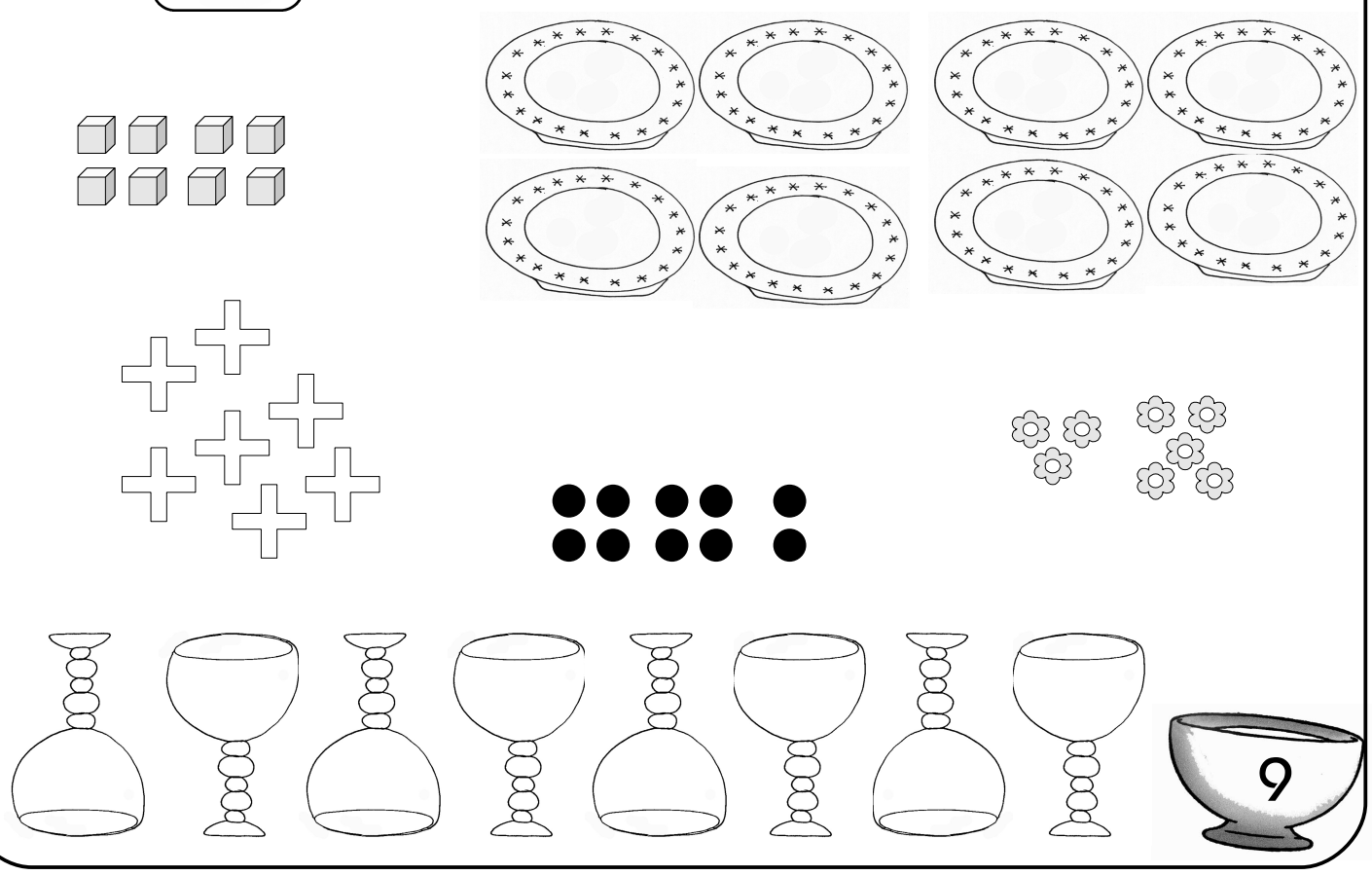

17

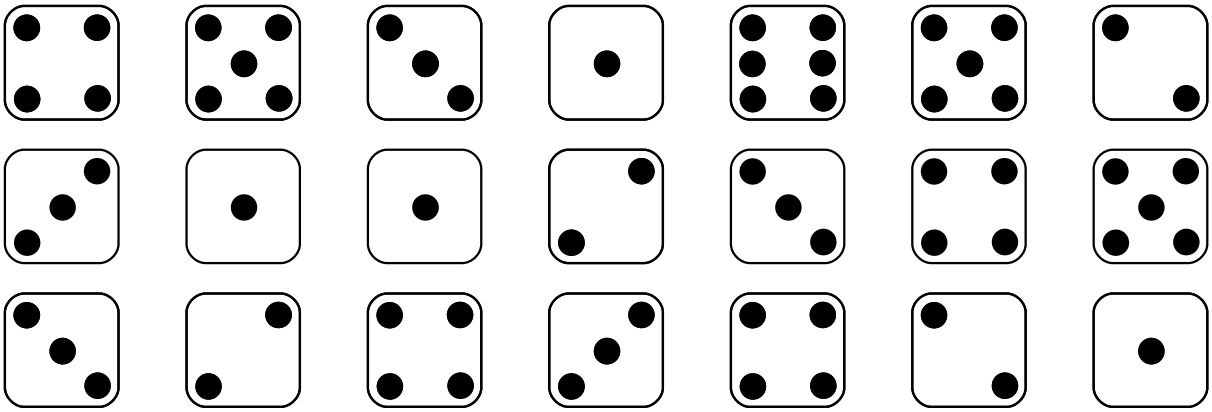

Colorie les dés qui font 8 en une même couleur.

18

Ecris < > ou =

5	6	2	8	5	1	1	7	3	5	0	1	2
8	9	9	3	3	8	9	4	8	3	3	2	8
7	3	5	1	9	9	1	9	8	2	5	5	9
8	3	10	4	4	8	3	5	7	8	8	3	9
5	8	7	8	5	7	9	3	2	2	5	7	8

19

Complète

8 = 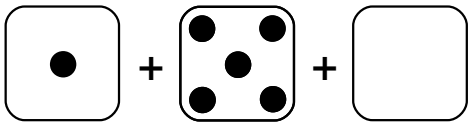 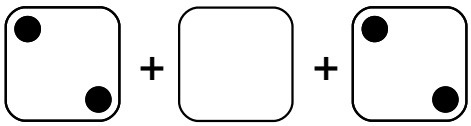 = 8

8 = 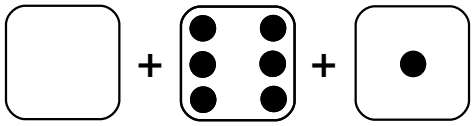 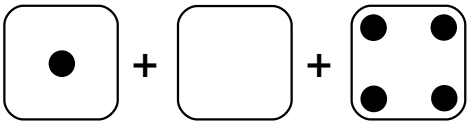 = 8

20 Complète les ensembles en regardant les dessins.

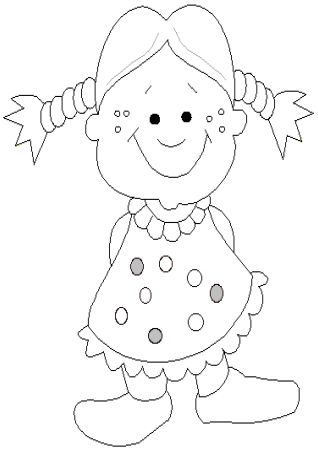

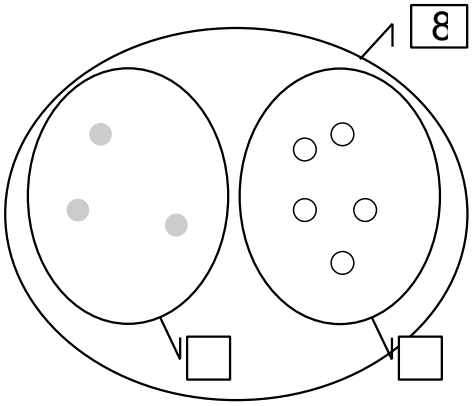

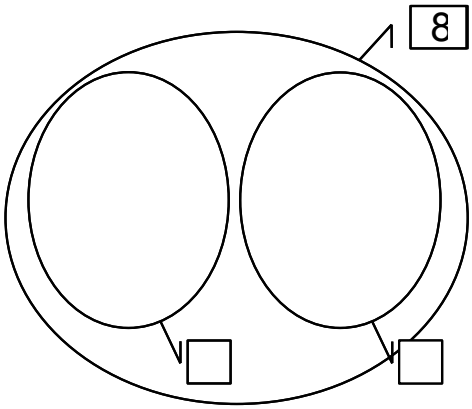

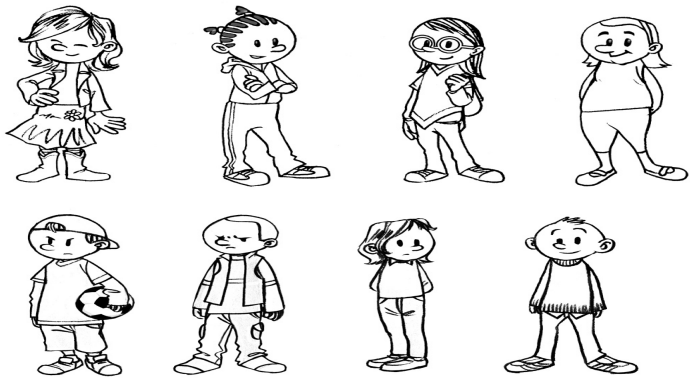

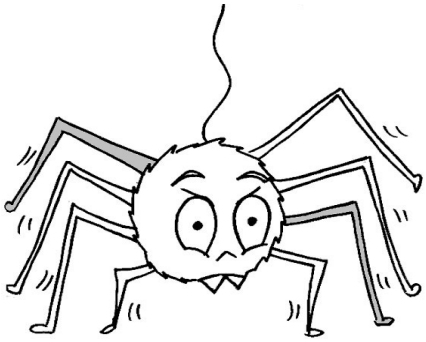

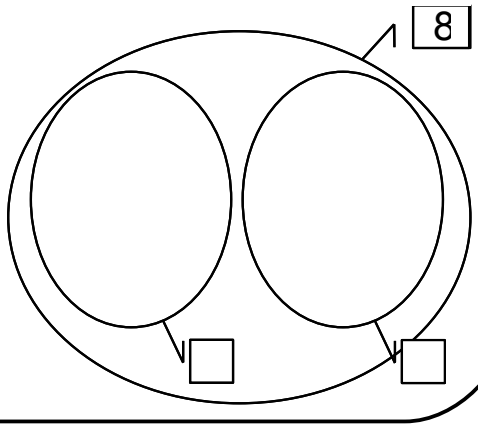

21 Dessine la situation.

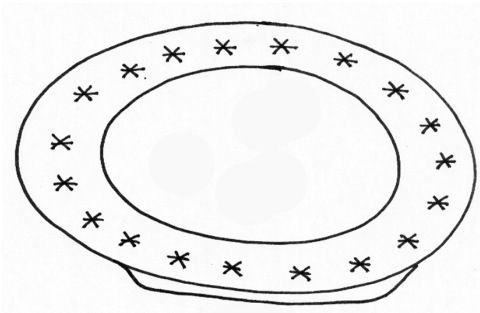

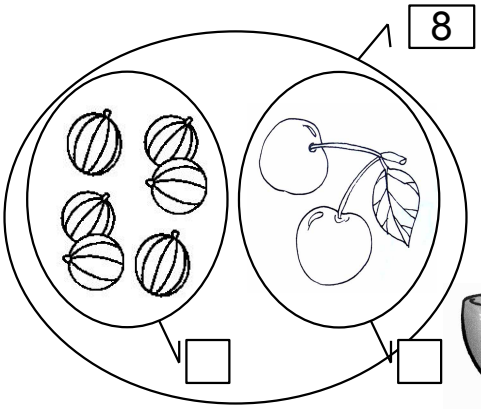

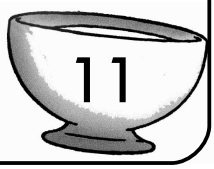

22 Complète les ensembles puis conclus.

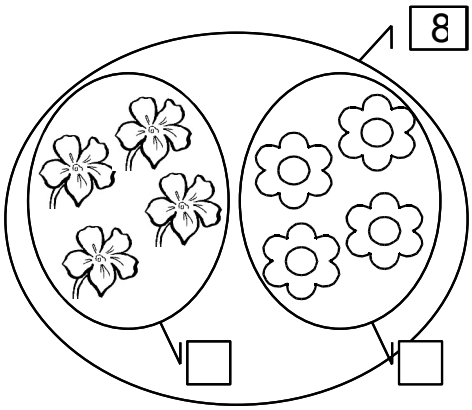

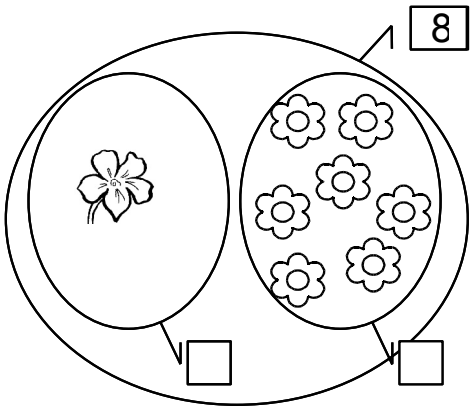

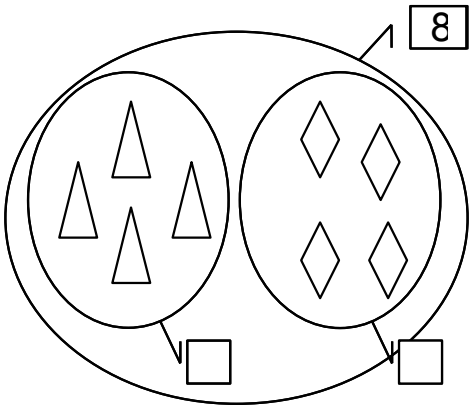

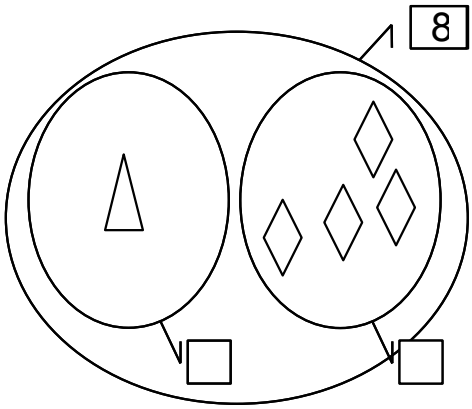

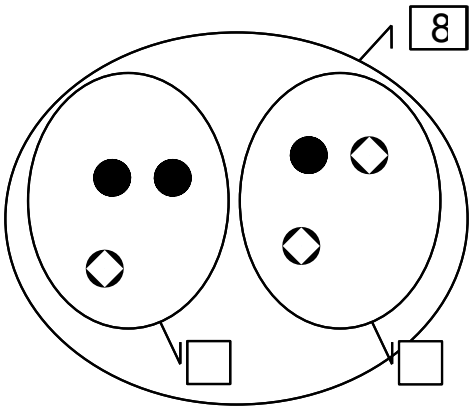

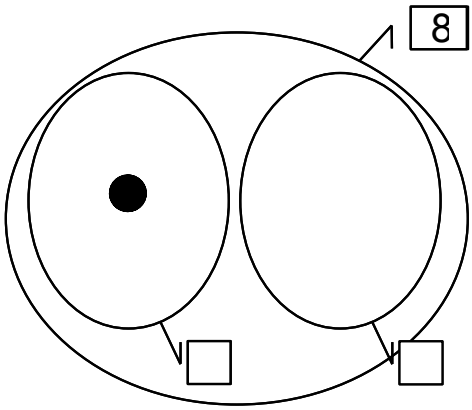

8	

8	

23 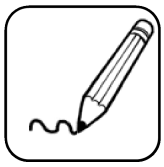

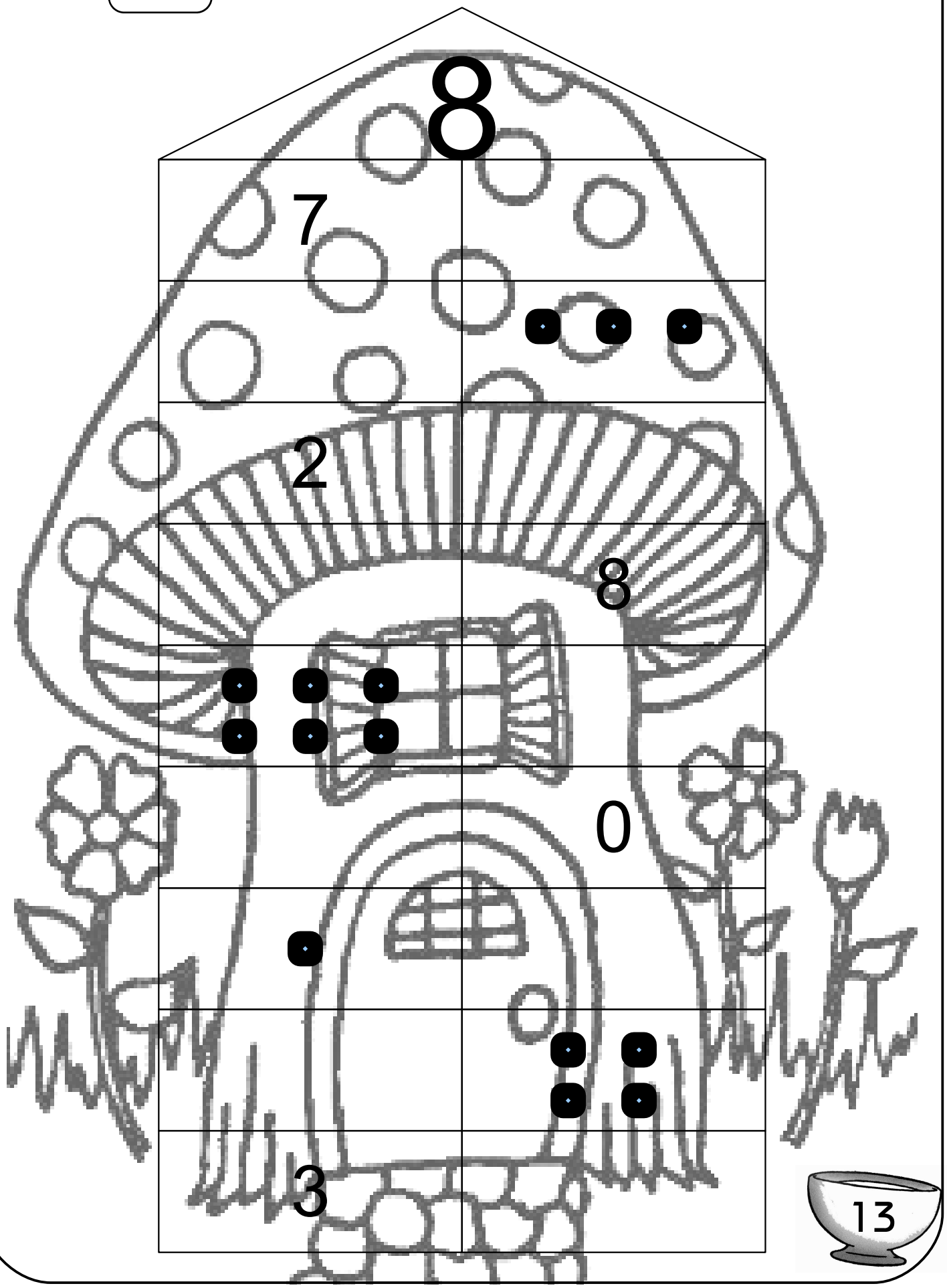

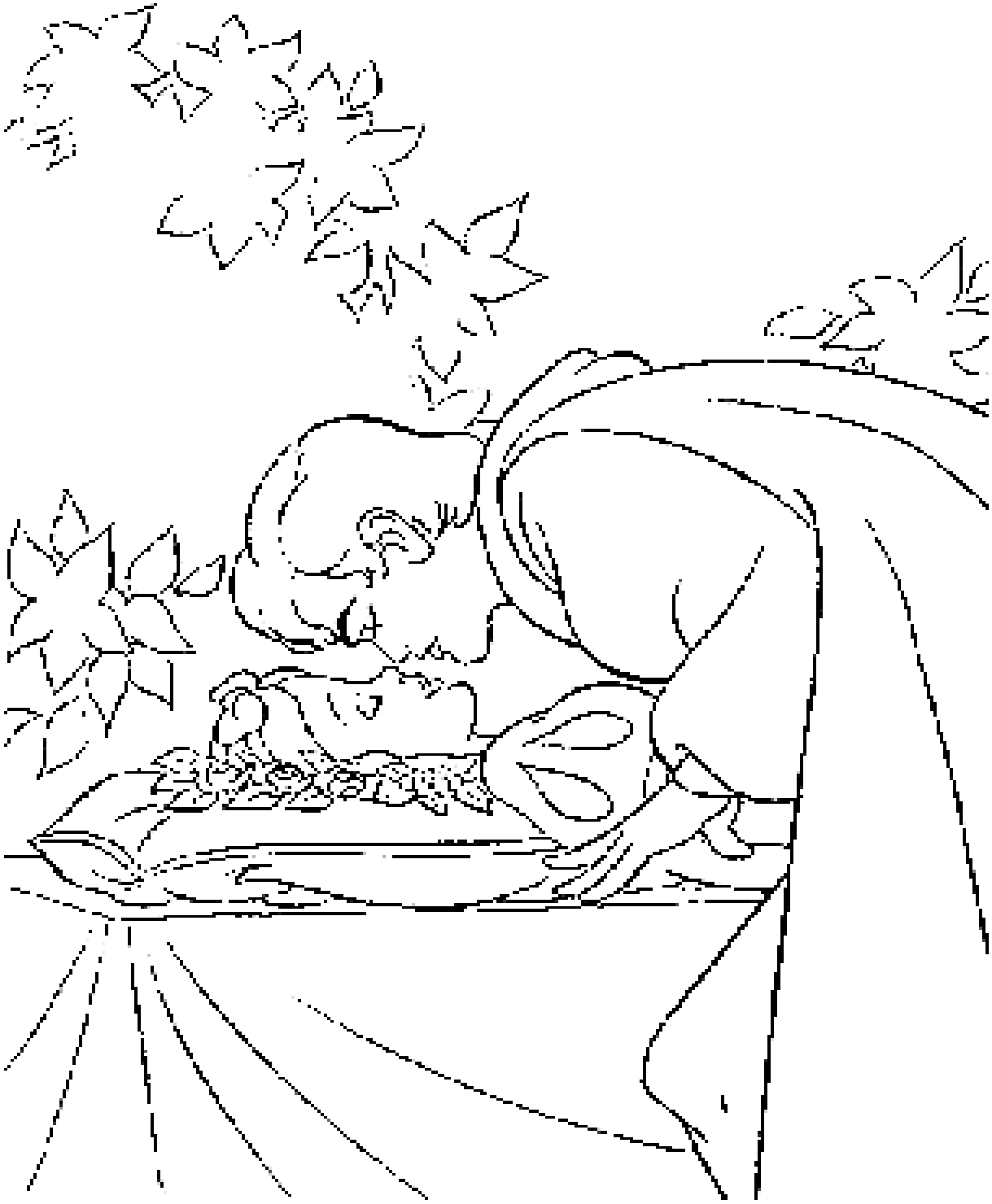

Complète la maison de 8.