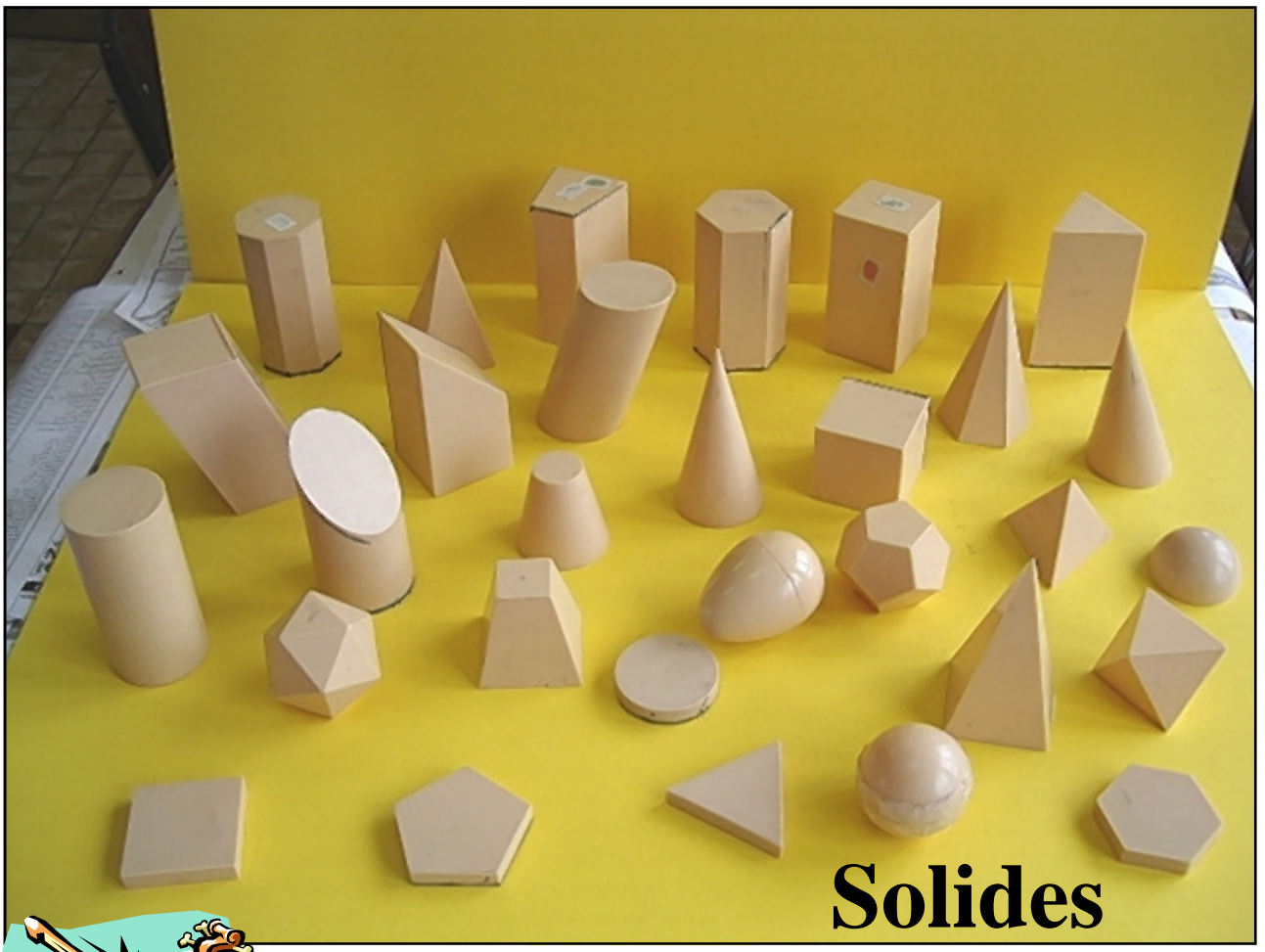
Solides

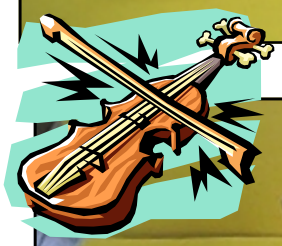

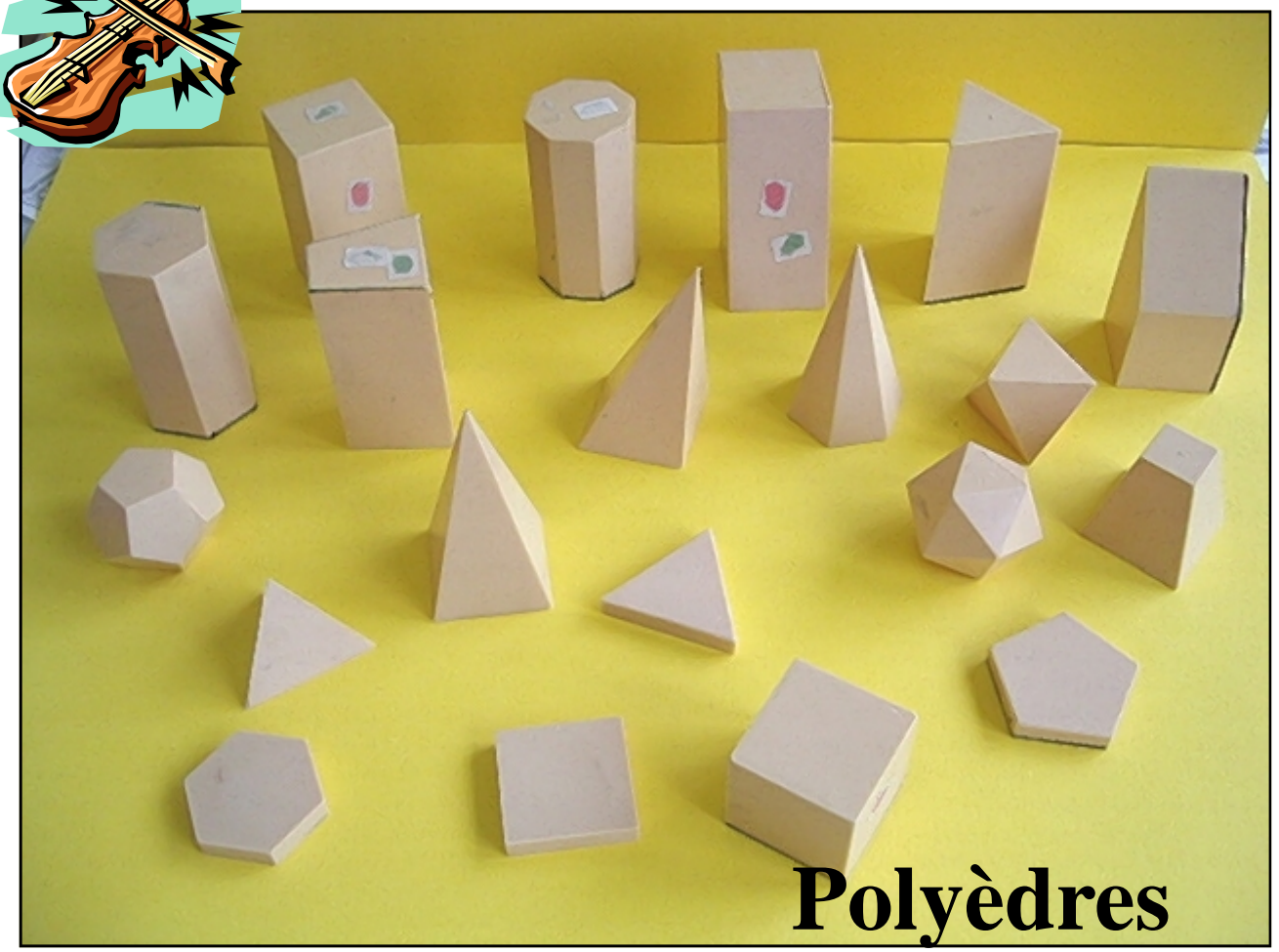
Polyèdres

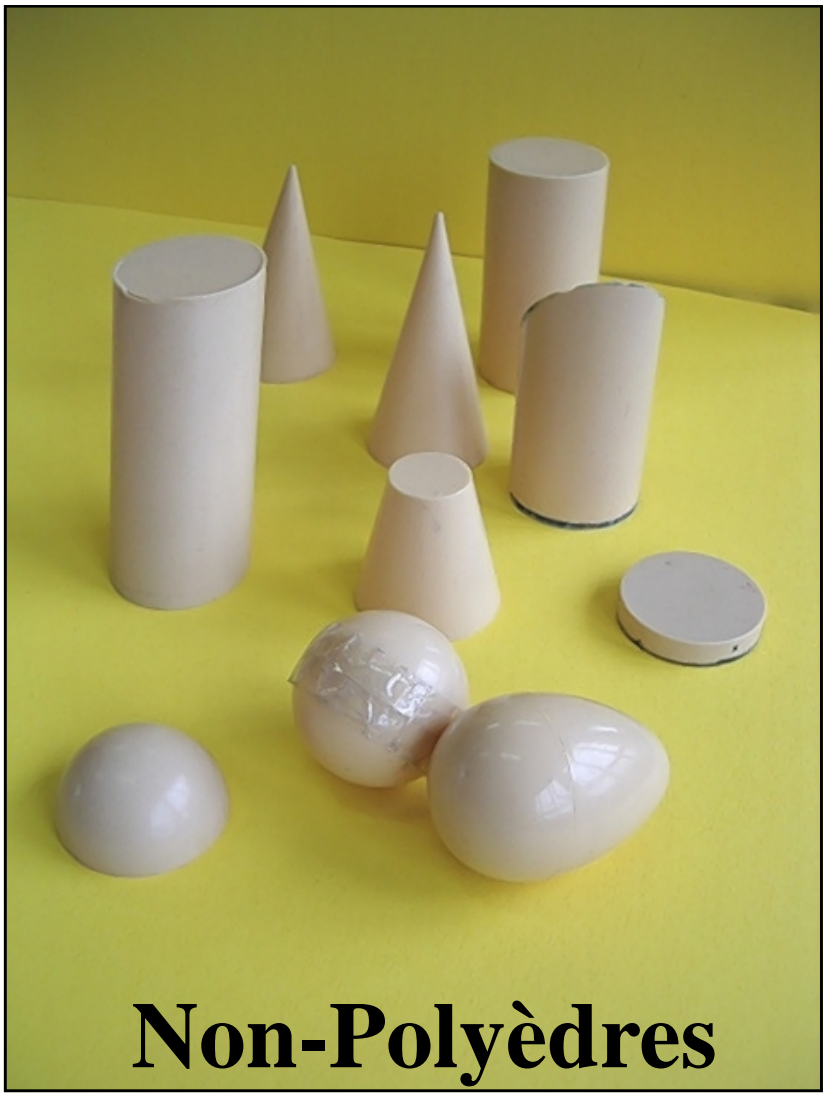
Non-Polyèdres

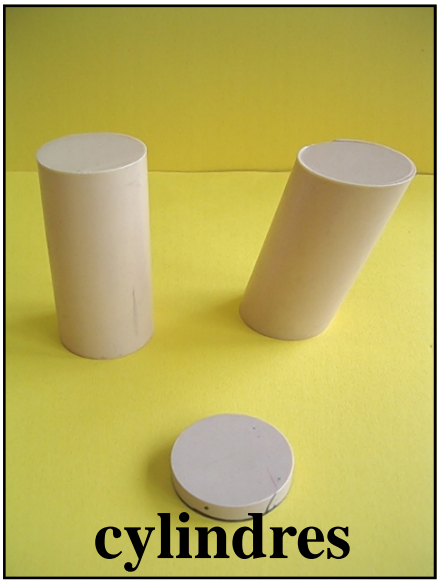
cylindres

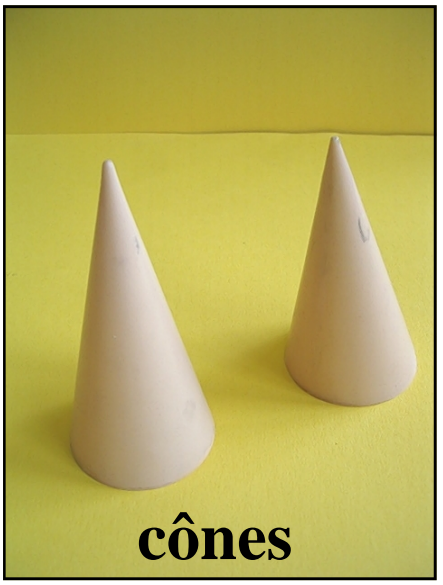
cônes

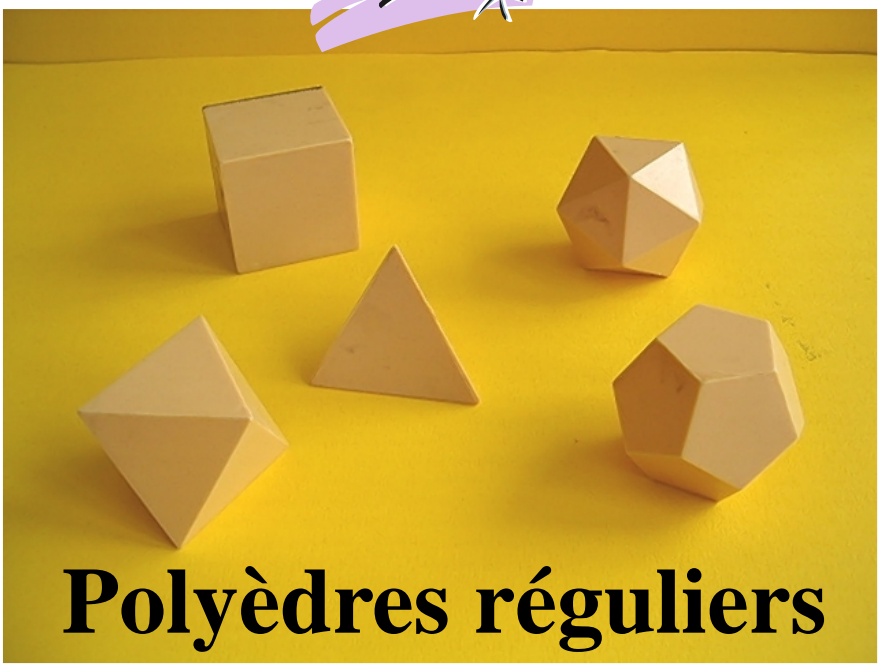
Polyèdres réguliers

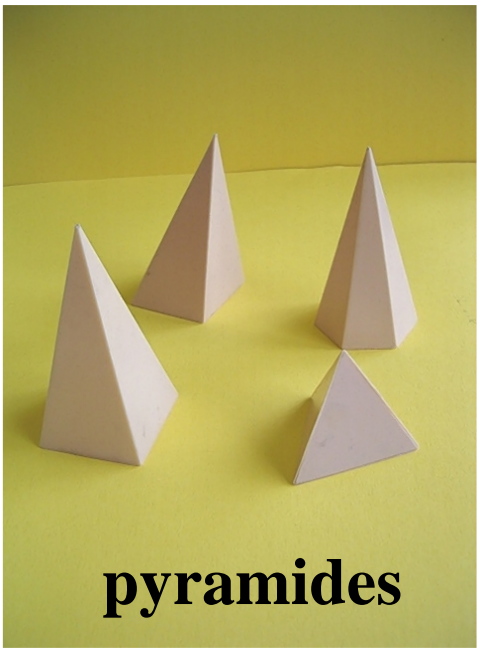
pyramides

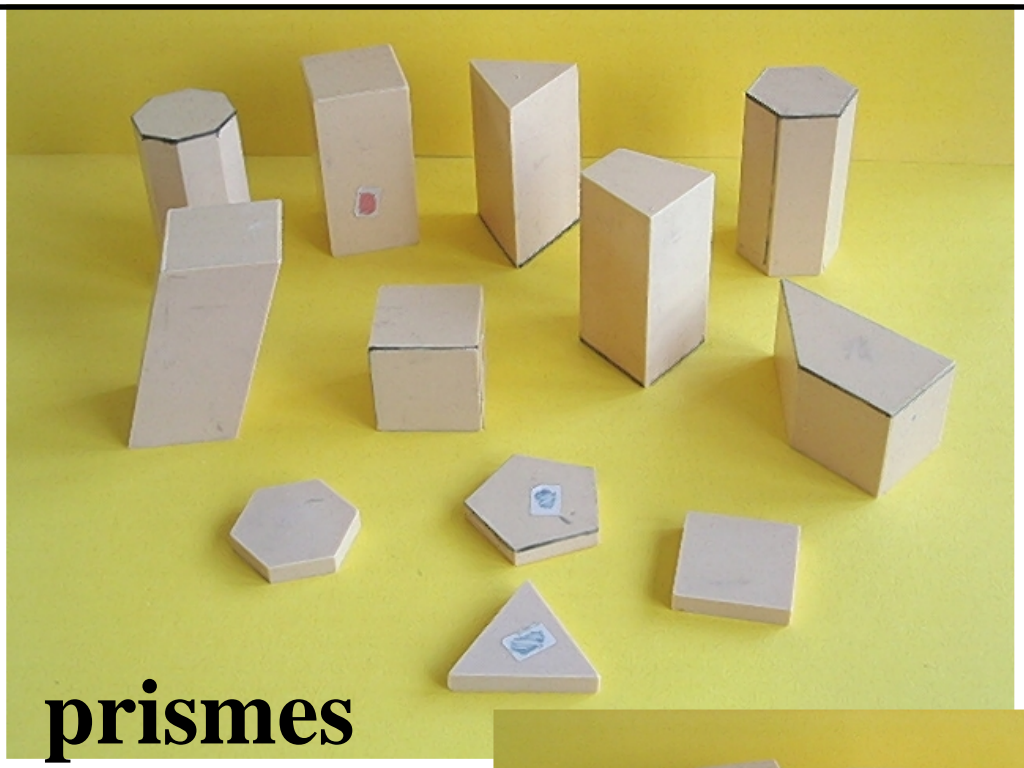

prismes

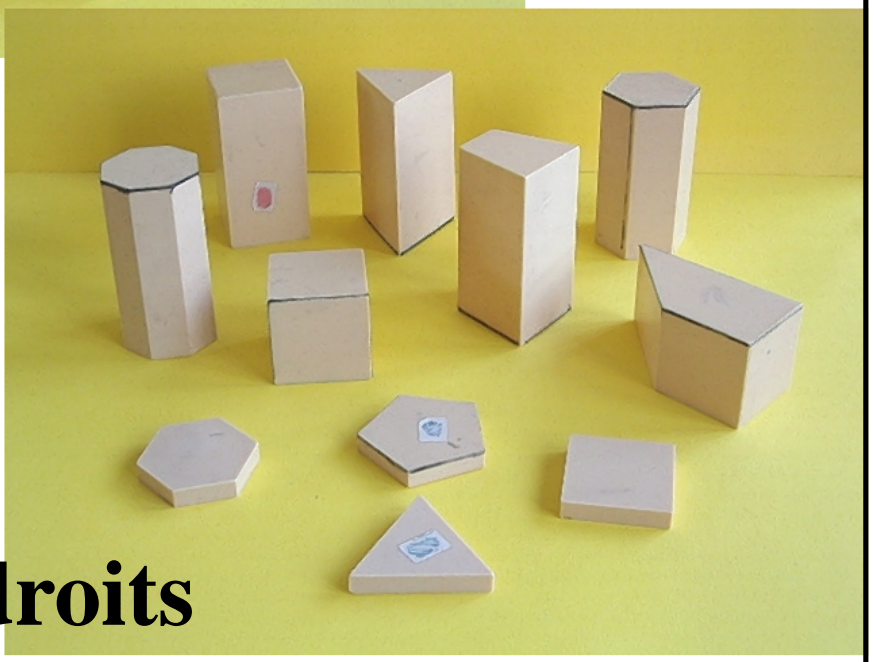

prismes droits

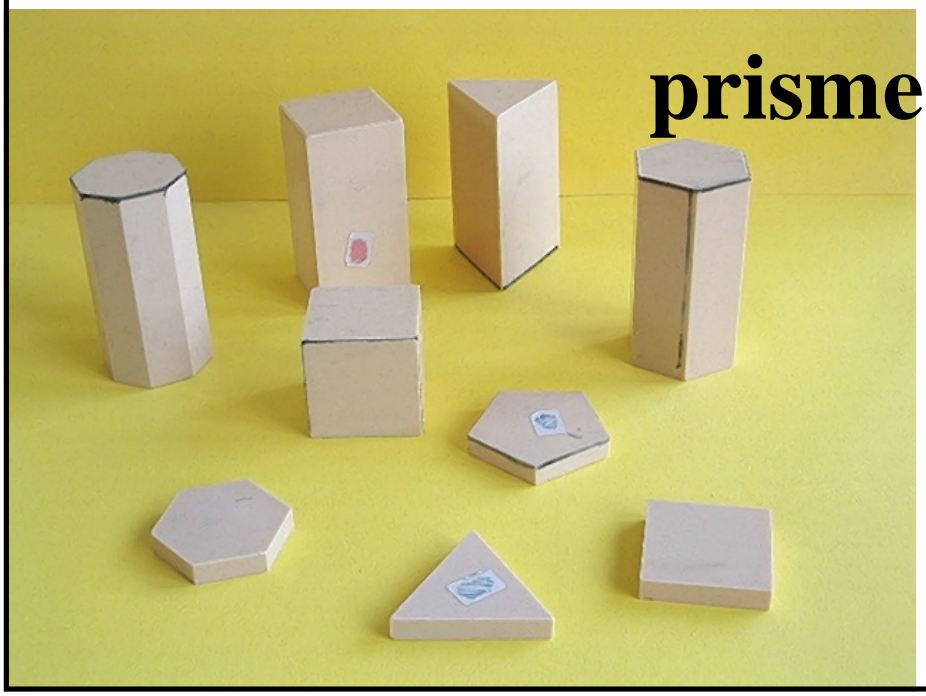

prismes réguliers

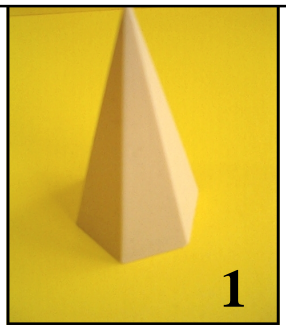
1

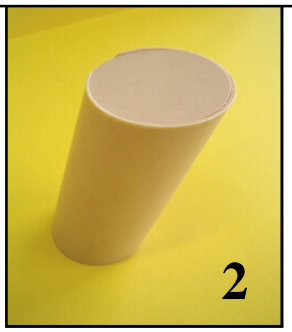
2

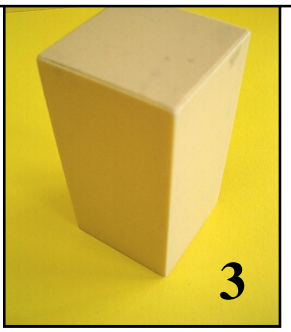
3

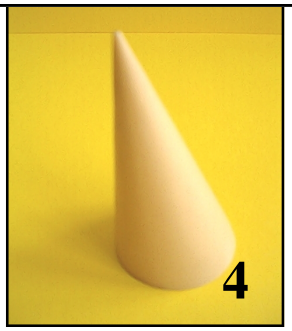
4

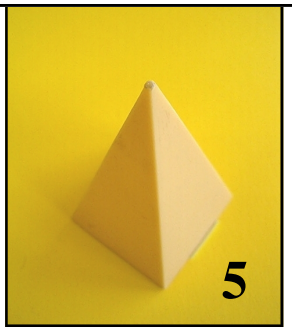
5

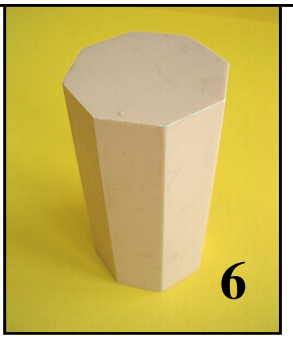
6

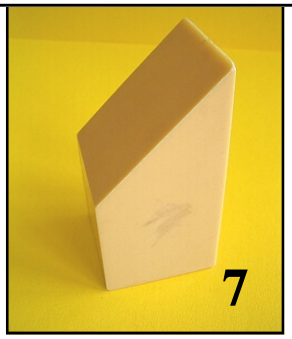
7

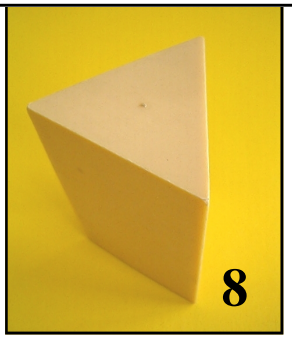
8

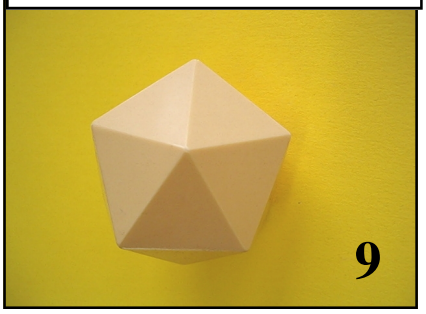
9

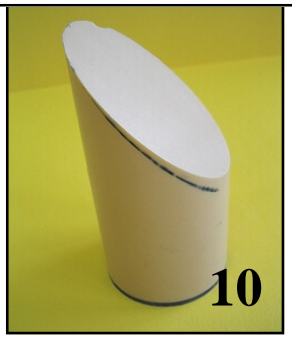
10

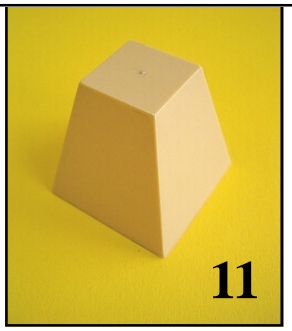
11

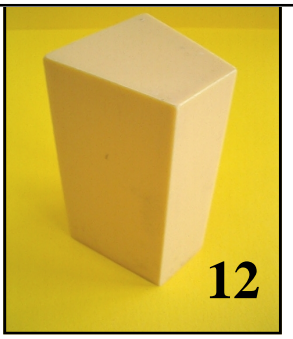
12

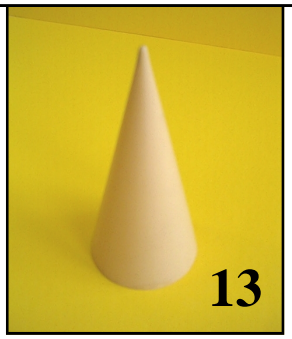
13

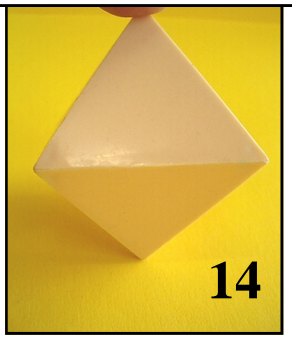
14

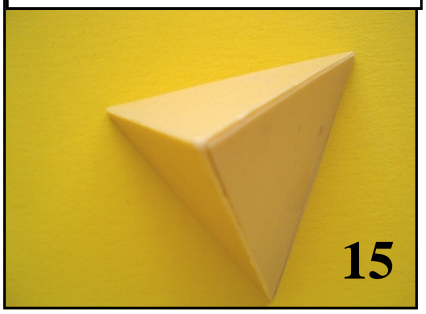
15

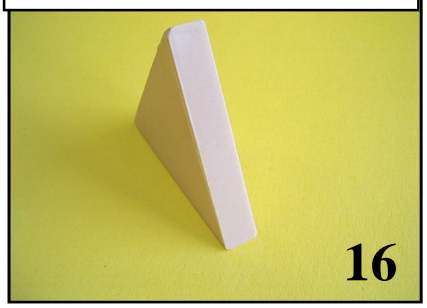
16

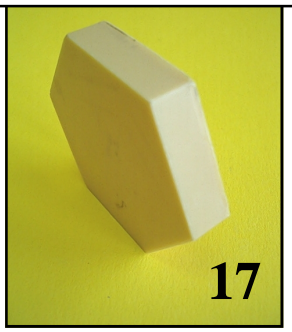
17

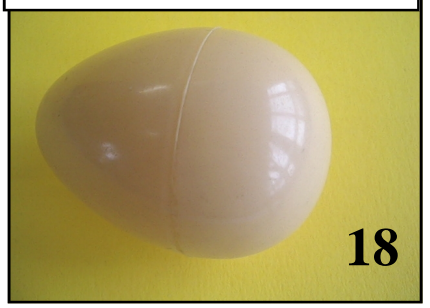
18

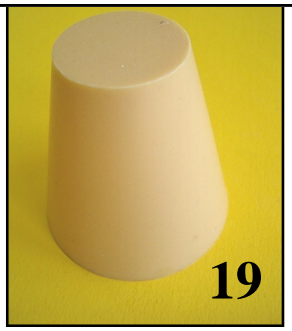
19

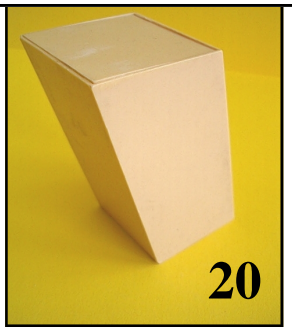
20

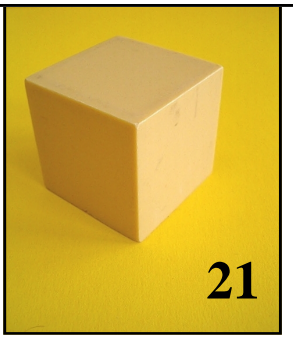
21

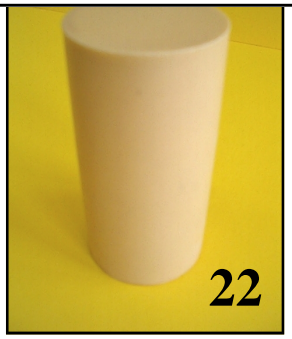
22

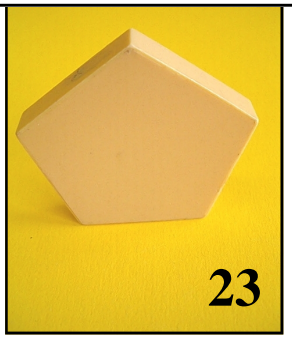
23

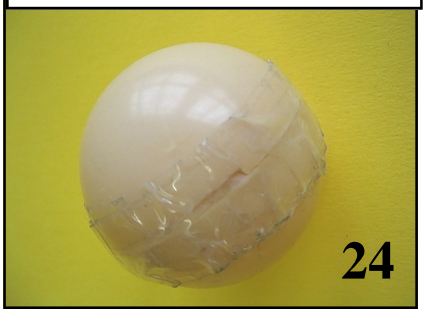
24

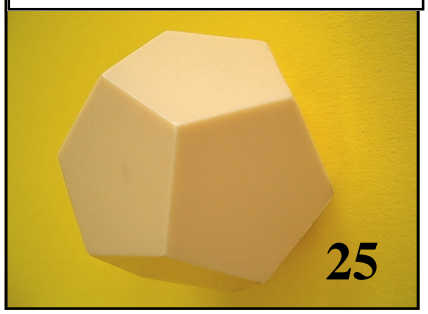
25

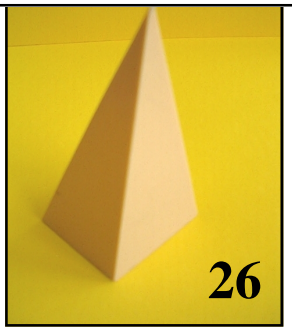
26

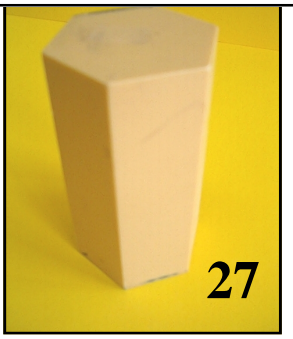
27

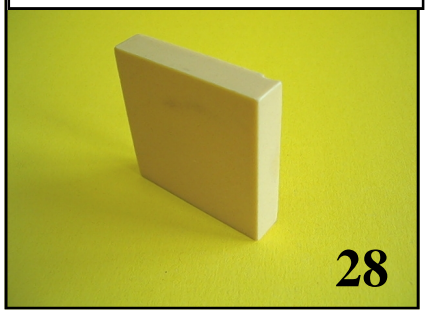
28

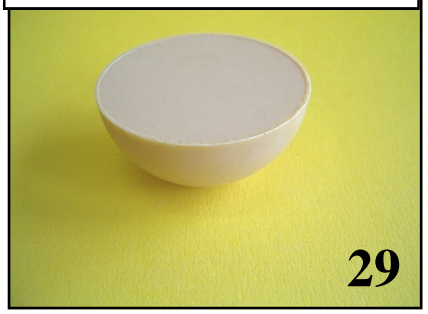
29

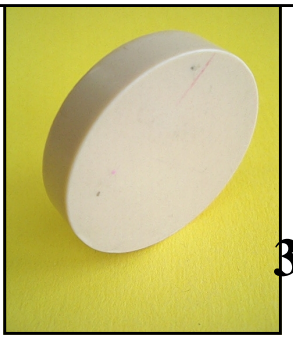
30

Donne en-dessous de chaque dessin le nom des solides qui pourraient avoir cette forme comme empreinte de base.

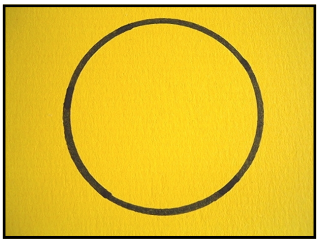	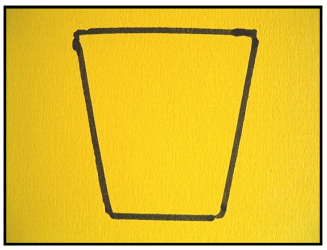	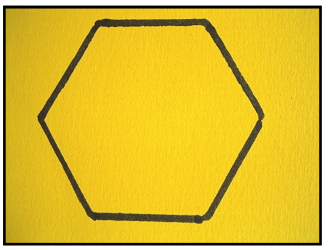
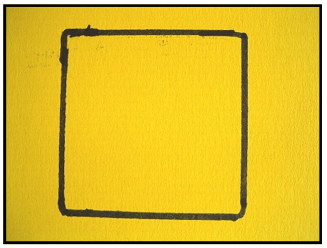	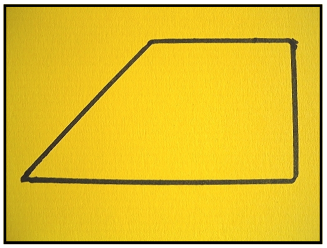	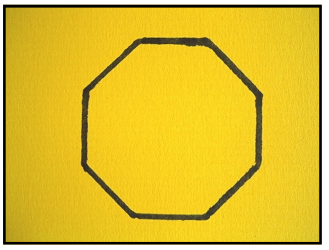
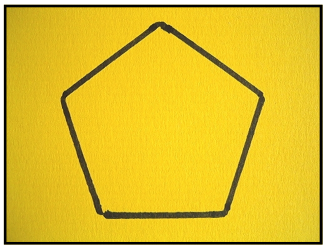	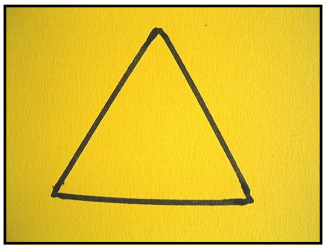	

Reconnais-tu ces solides placés dans une position inhabituelle ? .

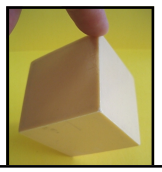	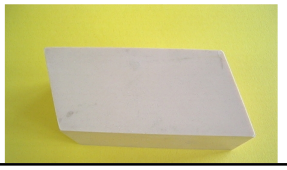	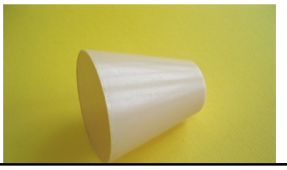
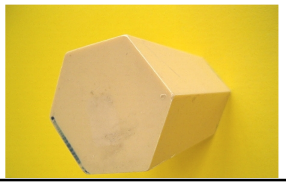	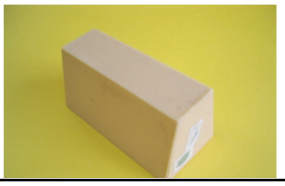	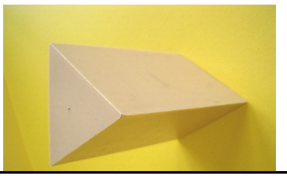
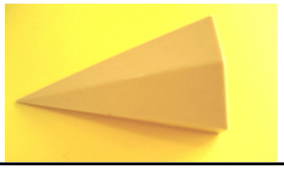	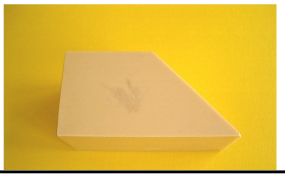	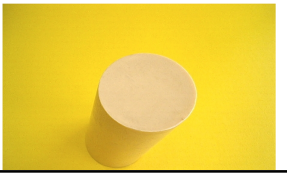